Matematikkhefte 1.klasse

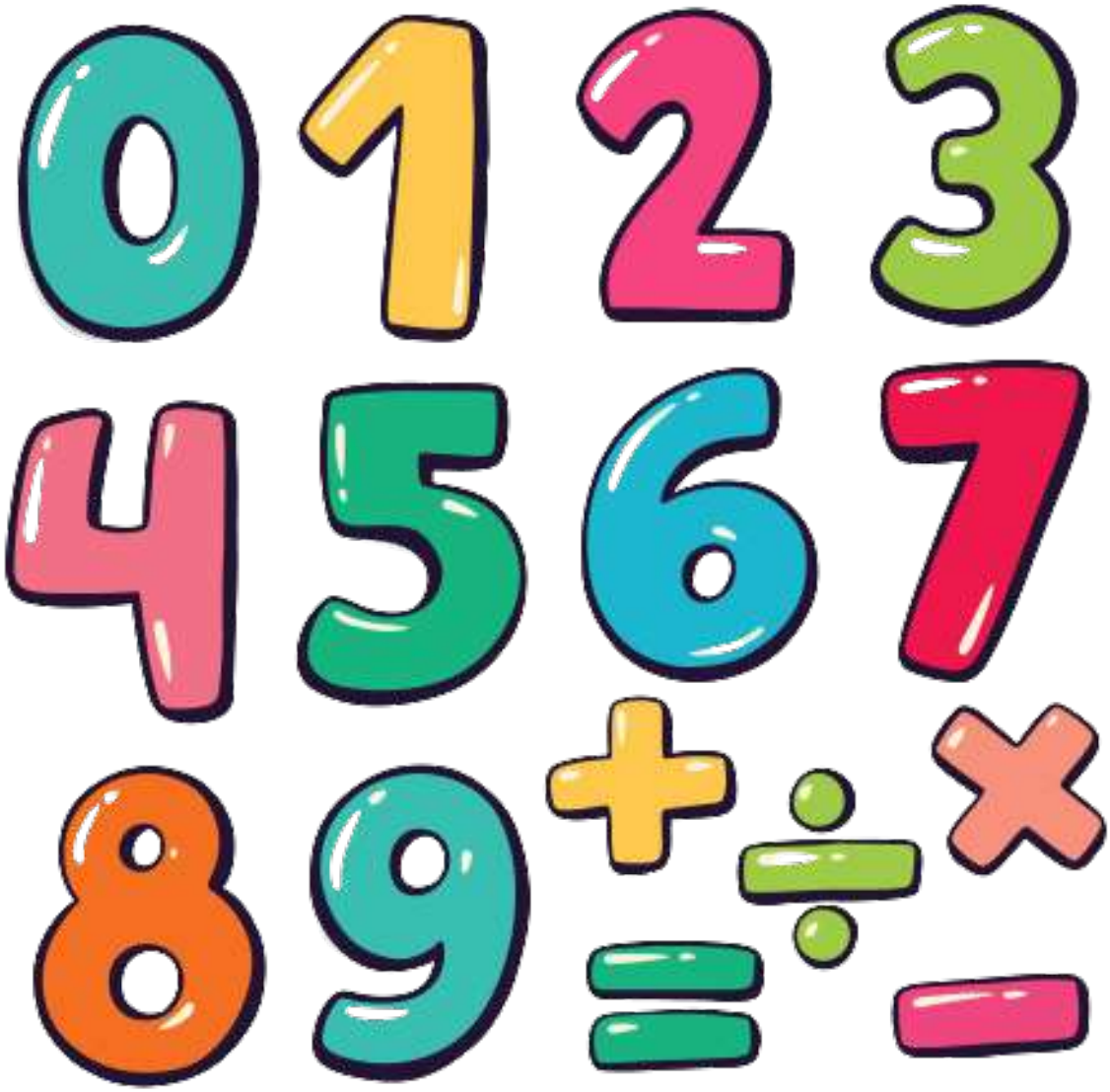

Navn: _____

Klasse: _____

© lekogskole.no

Fargelegg tallene

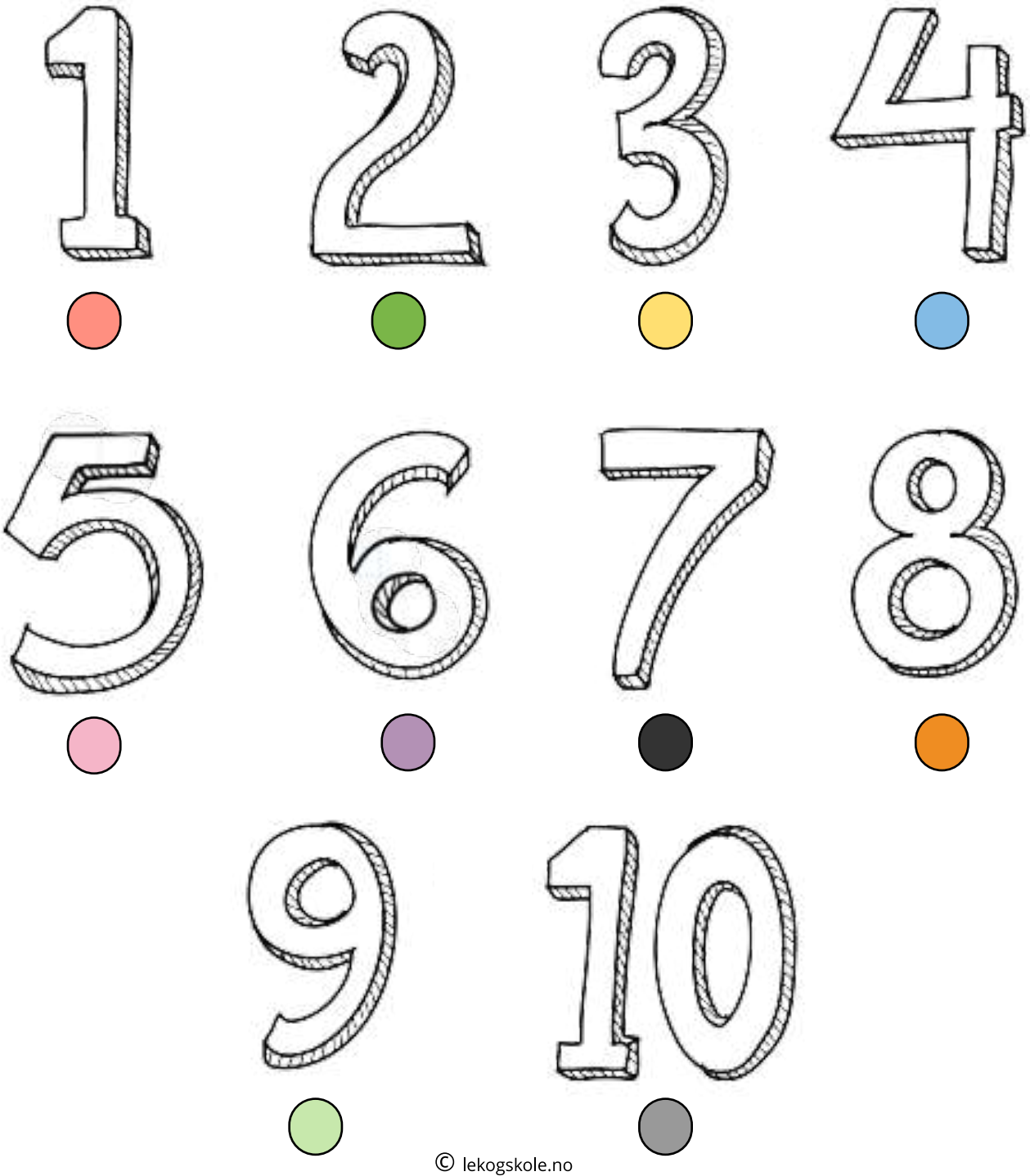

Fargelegg tallene i samme farge som sirkelen.

© lekogskole.no

Fargelegg riktig antall

Fargelegg så mange som tallet viser.

Fargelegg: 8 epler

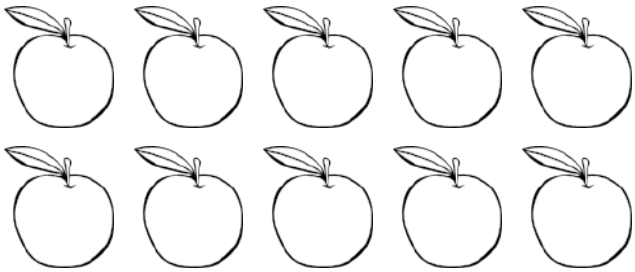

Fargelegg: 4 bananer

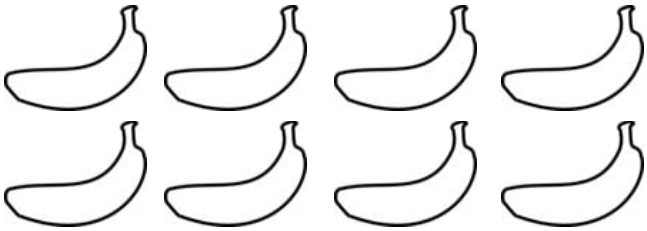

Fargelegg: 6 jordbær

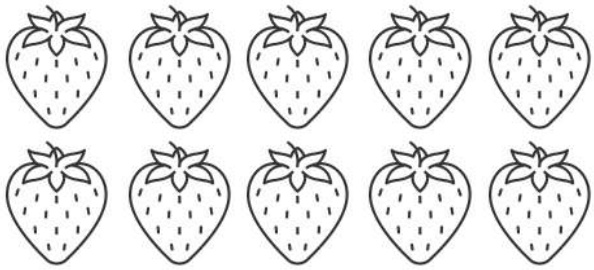

Fargelegg: 3 pærer

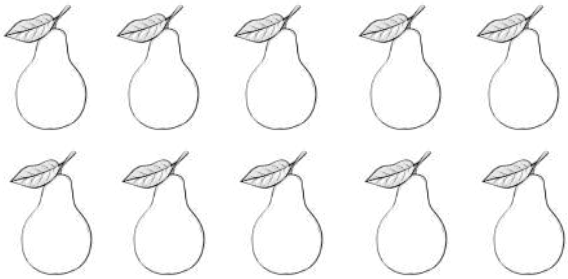

© lekogskole.no

Fargelegg bjørnen

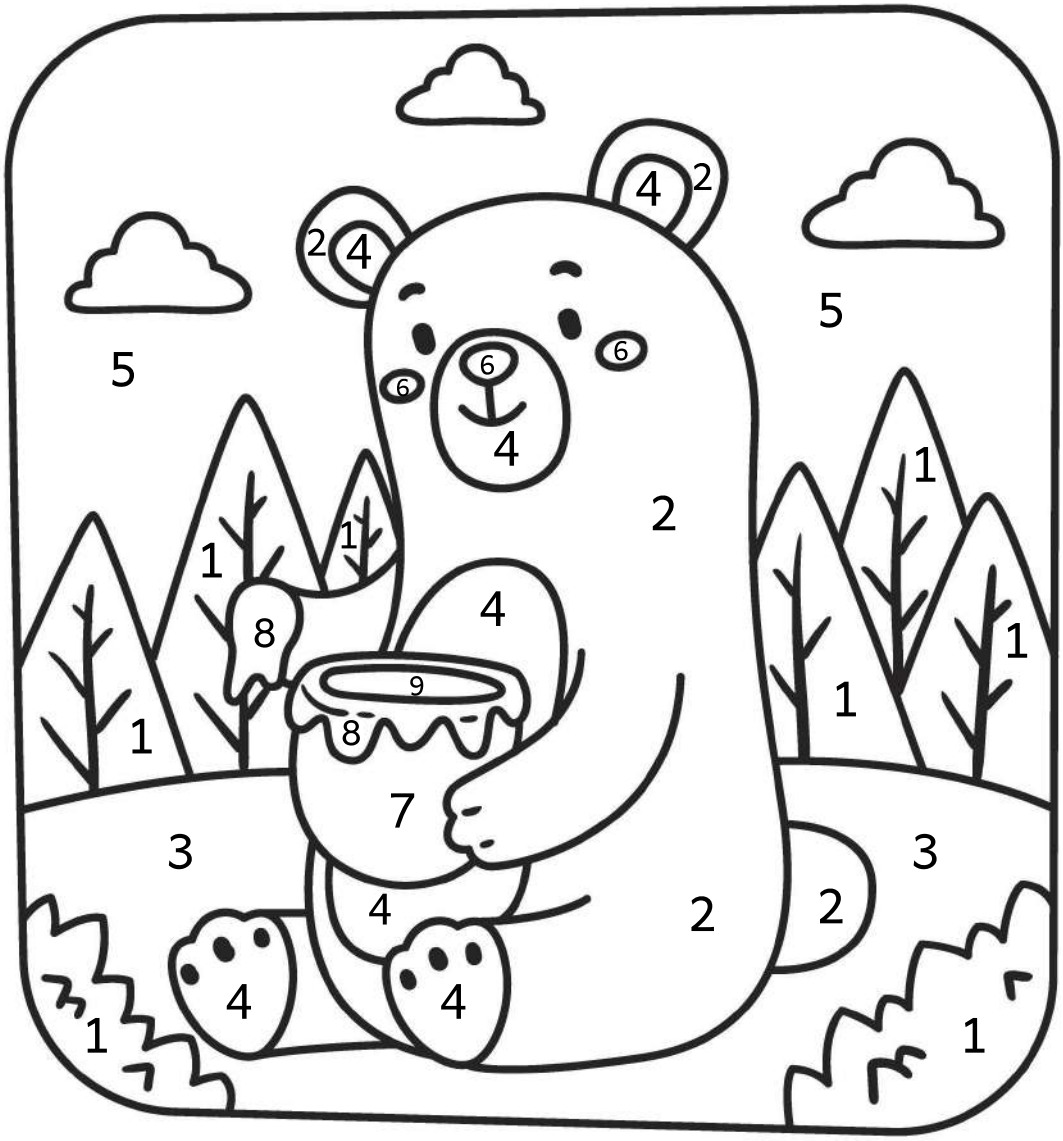

Fargelegg bildet med riktig farge.

1 2 3 4 5

6 7 8 9

© lekogskole.no

Tallrekke

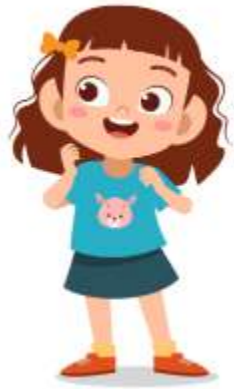

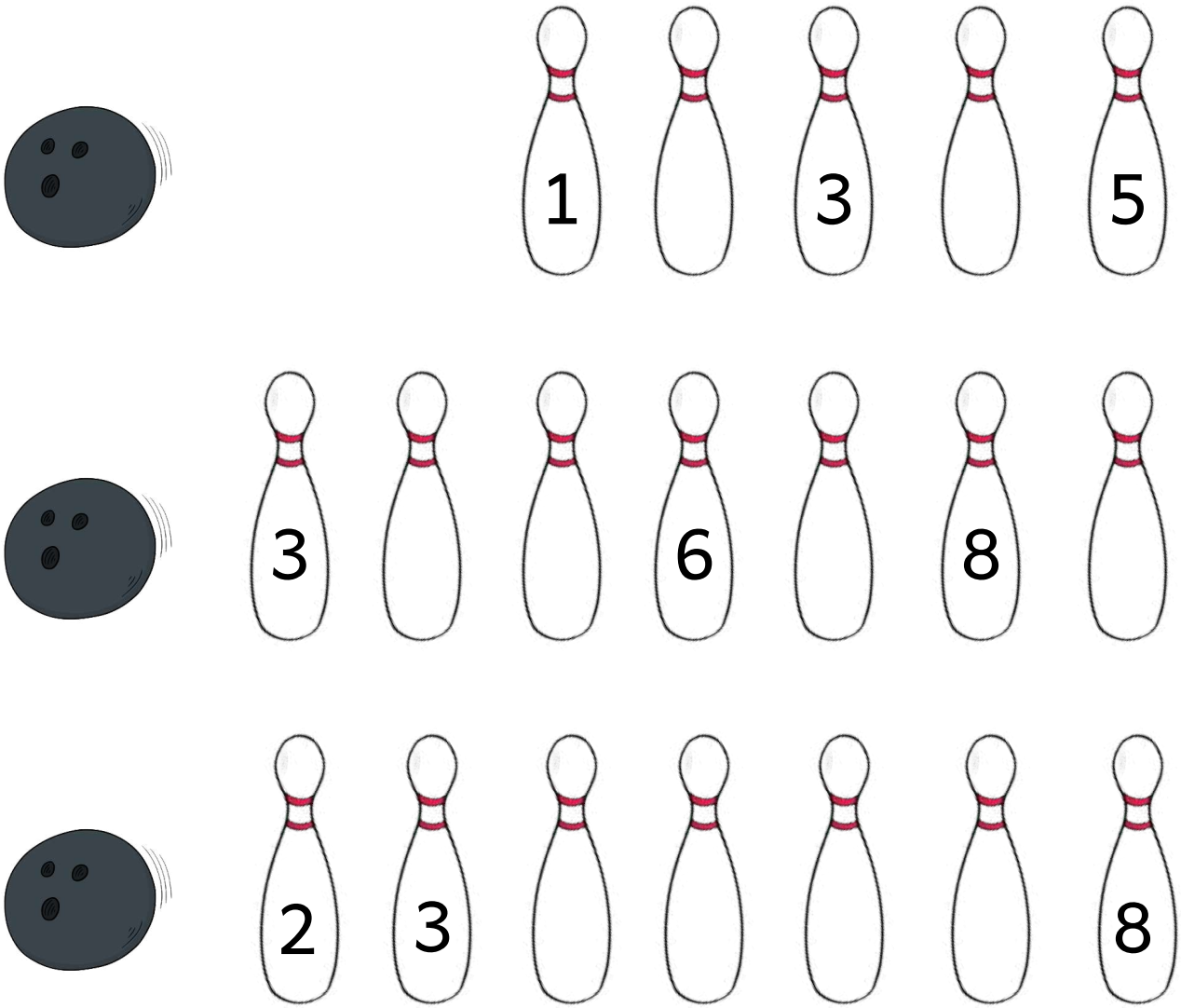

Skriv de riktige tallene på kjeglene.

© lekogskole.no

Hvor mange er det?

Tell hvor mange det er.
Skriv tallet på linjen.

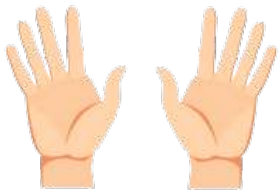

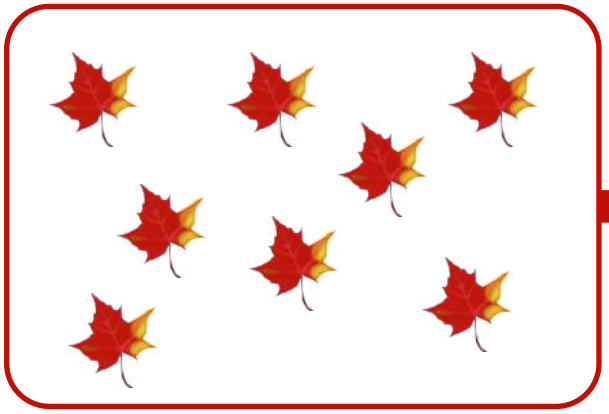

_____

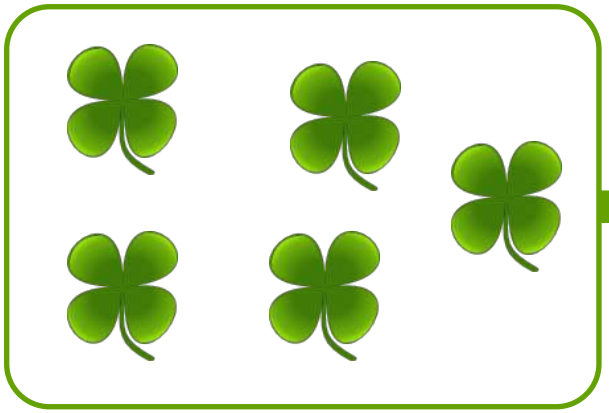

_____

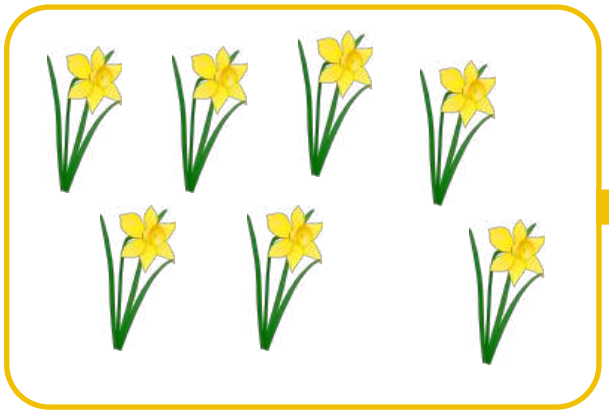

_____

© lekogskole.no

Hvor mange sko er det?

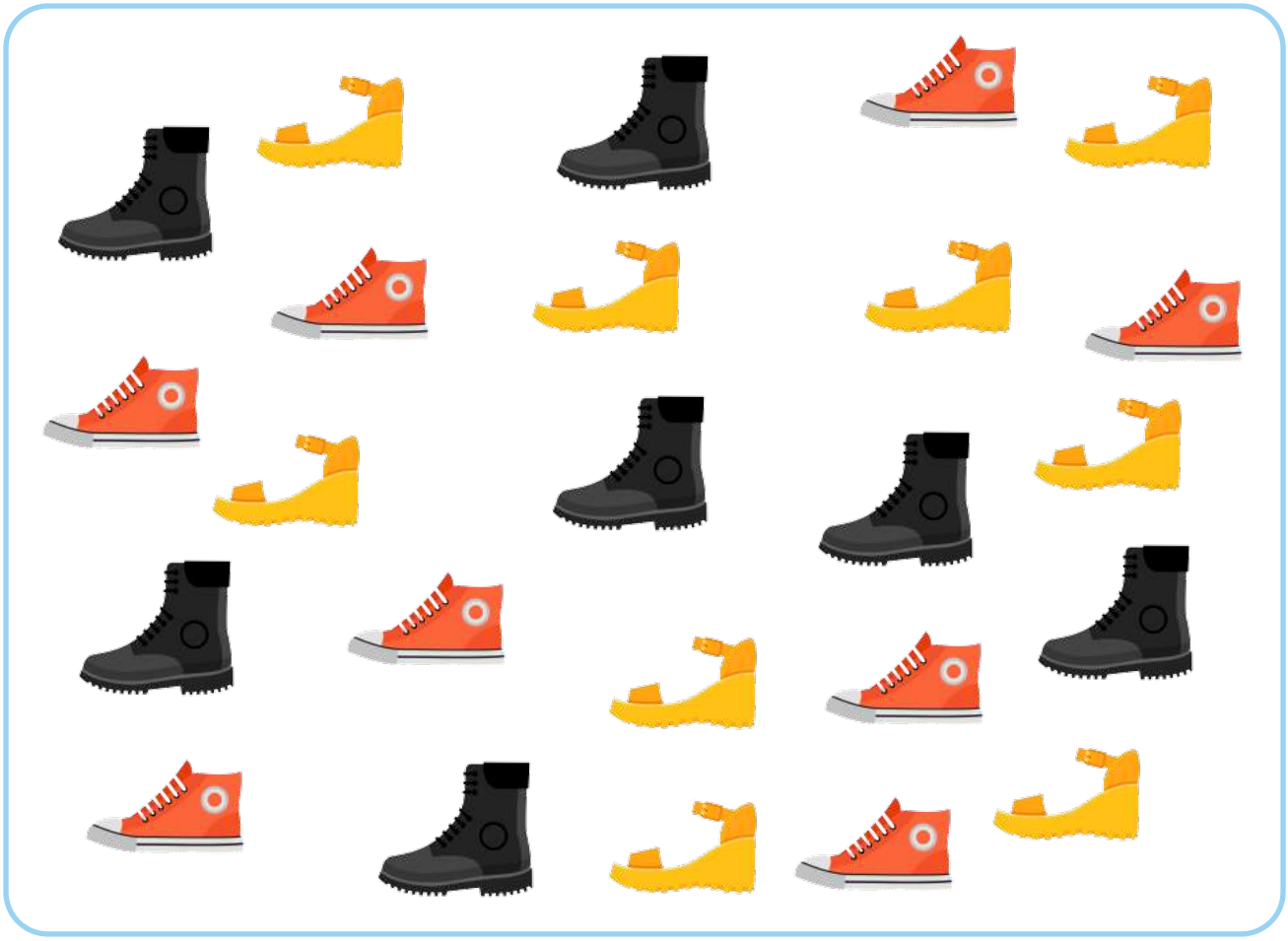

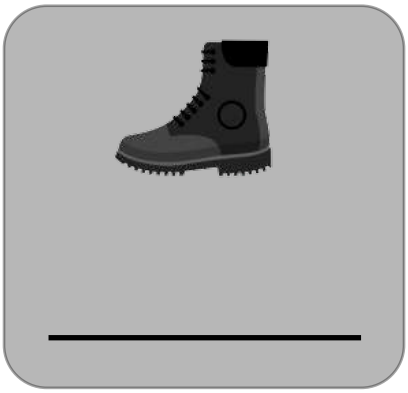

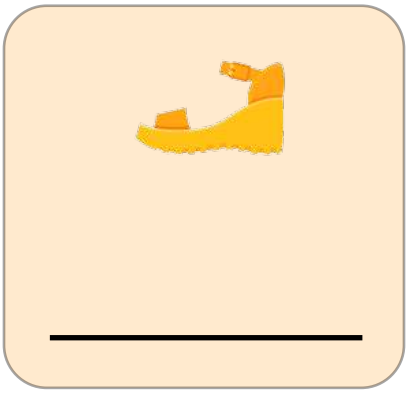

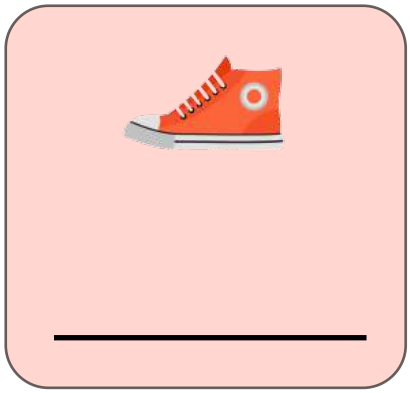

Hvor mange er det av hver sko?

© lekogskole.no

Finn like tall

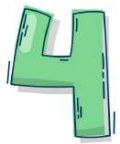

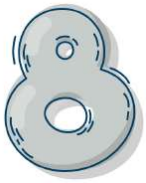

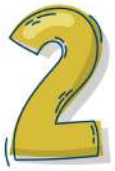

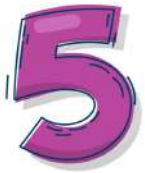

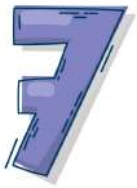

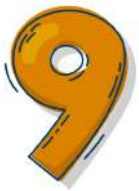

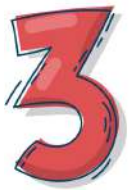

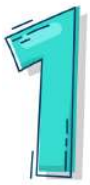

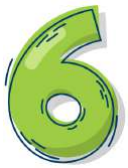

Sett en strek mellom de tallene som er like.

1

4

2

3

5

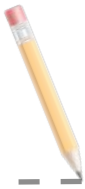

7

9

8

6

© lekogskole.no

Finn samme antall

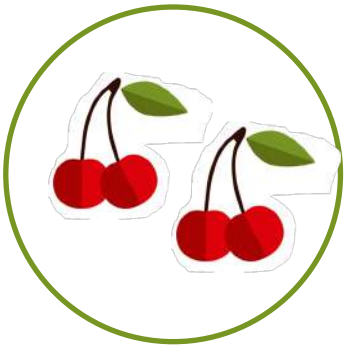

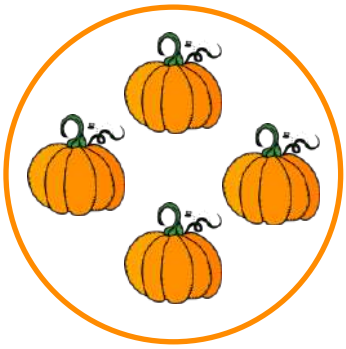

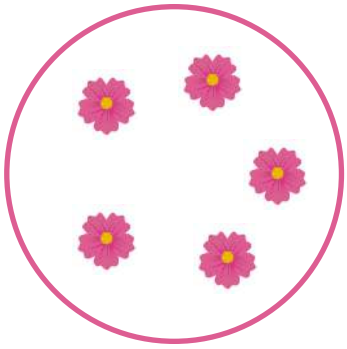

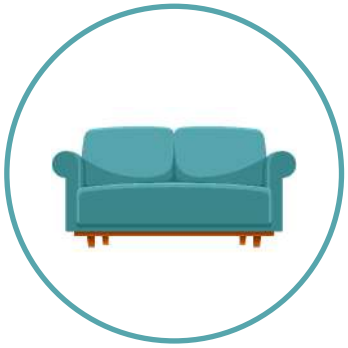

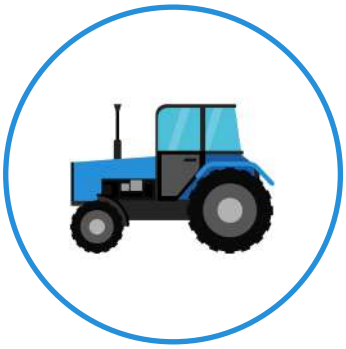

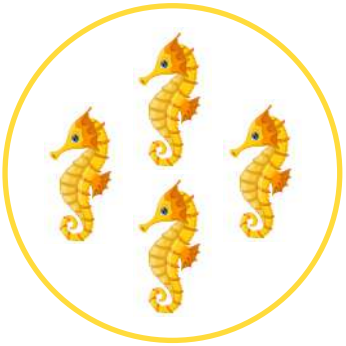

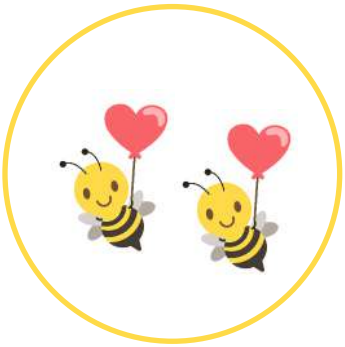

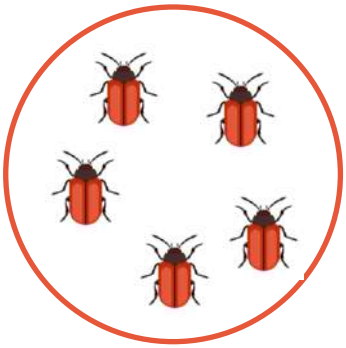

Sett strek mellom to sirkler med like mange figurer.

© lekogskole.no

Del inn i 5

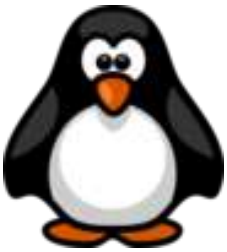

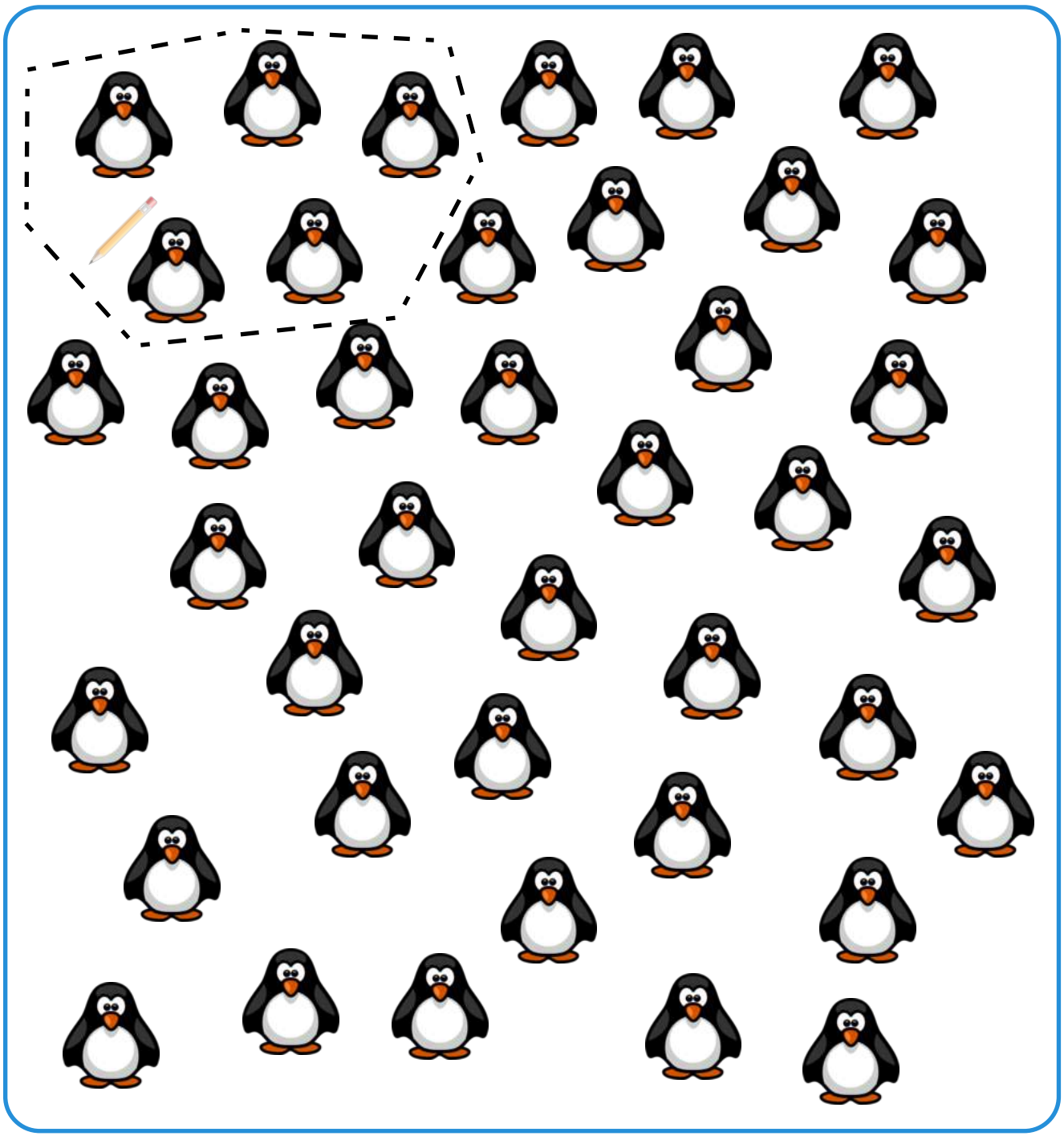

Del pingvinene inn i grupper på 5.

© lekogskole.no

Samme antall

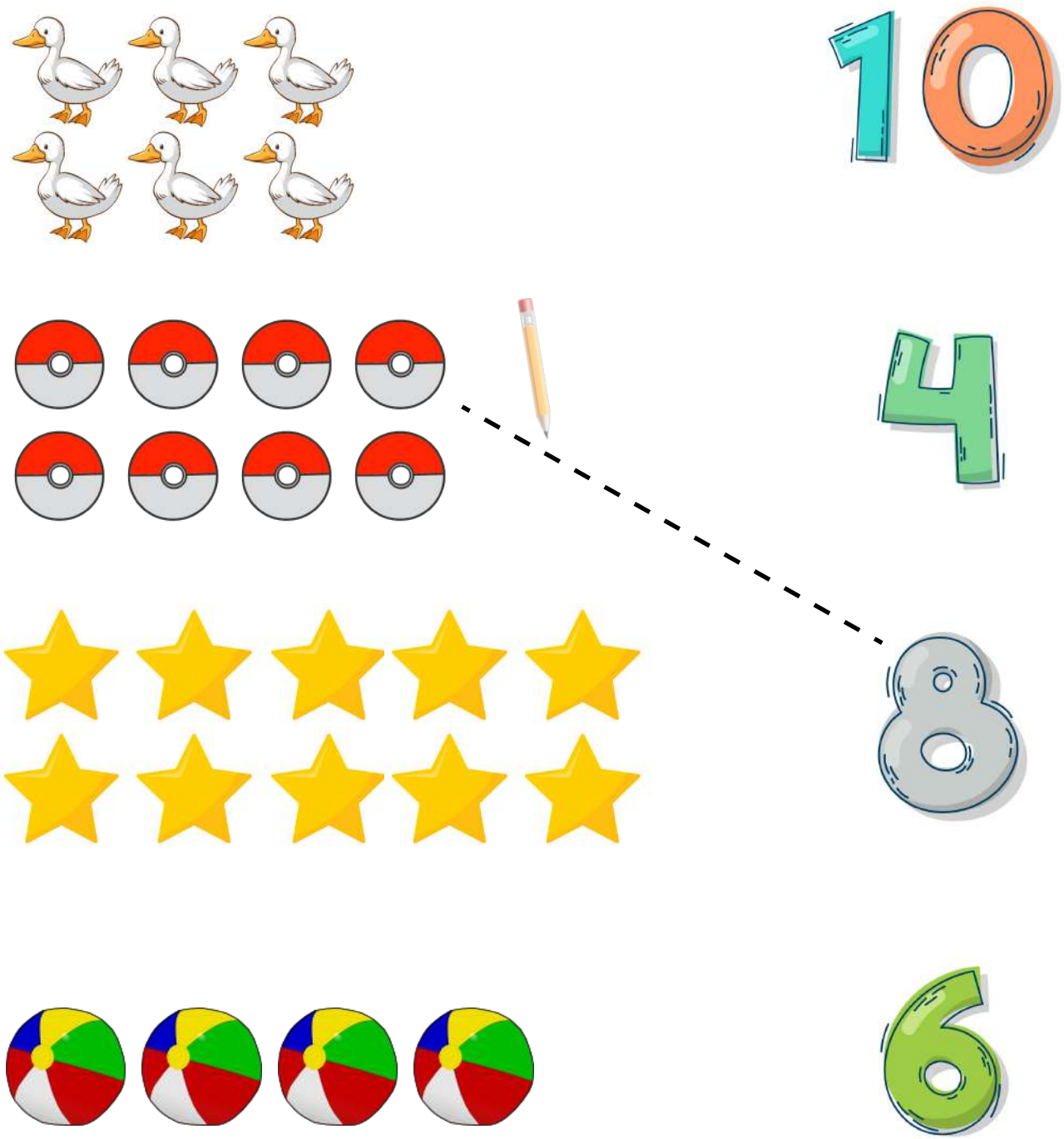

Sett strek fra figurene til rett tall.

© lekogskole.no

Hvor mange mål?

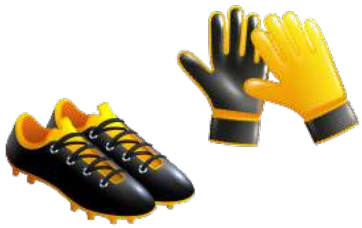

Regn ut den totale målskåren.

3	vs	1		4
2	vs	3		
4	vs	4		
8	vs	1		
2	vs	5		
3	vs	6		

© lekogskole.no

Tell pengene

Tegn pengene.

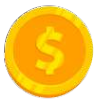 = 1 kr.

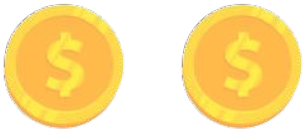 2 kr.

6 kr.

9 kr.

7 kr.

4 kr.

© lekogskole.no