






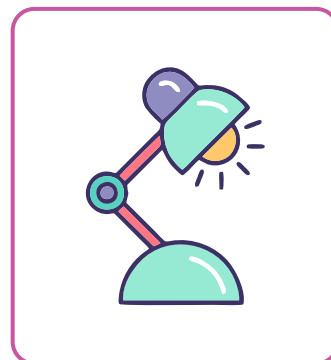










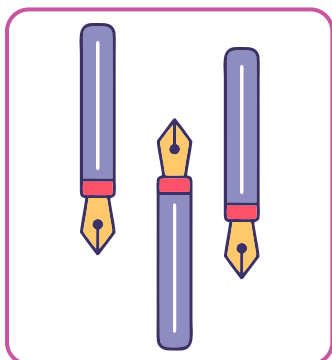


Finn antallet og tegn en strek.





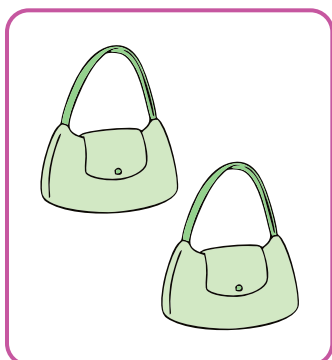

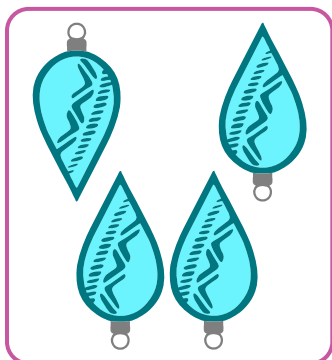




Finn antallet og tegn en strek.








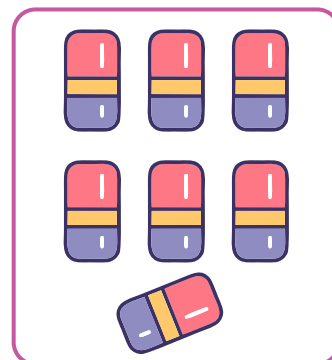



Finn antallet og tegn en strek.










Finn antallet og tegn en strek.









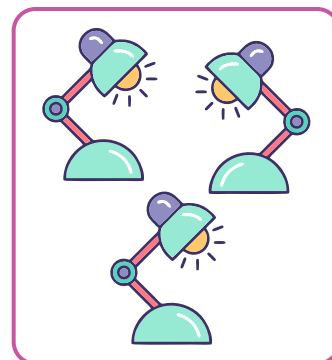


Finn antallet og tegn en strek.










Finn antallet og tegn en strek.



Finn antallet og tegn en strek.




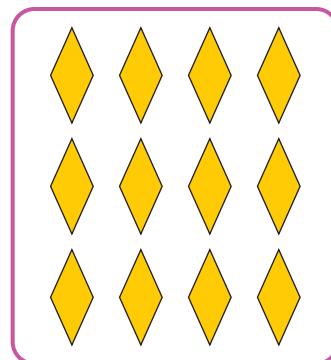




Finnt antallet og tegn en strek.





Finn antallet og tegn en strek.



# Finn antallet og tegn en strek.

