Year 6 Maths Activity Mat

Section 1

At 4am, the temperature is -3°C. By midday the temperature has risen by 11°C. In the following 11 hours, the temperature falls by 14°C. What is the temperature at 11pm?

Section 2

Calculate in your head:

254 + 340 =

281 + 412 =

756 – 106 =

501 – 89 =

Section 3

Calculate:

11 × (7 + 2) =

9 + 5 × 5 =

(21 + 9) ÷ 3 =

Section 4

Circle any fraction and decimal equivalent to $\frac{3}{10}$.

0.3 $\frac{9}{30}$ $\frac{10}{40}$ 0.35 $\frac{1}{3}$ $\frac{6}{20}$

Section 5

Angela has $5.25 in her purse, $17.28 in her bank account and $2.70 in her pocket. How much money has she altogether, rounded to the nearest dollar?

Section 6

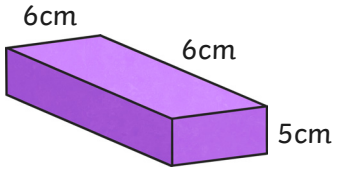

Calculate the volume of this cuboid:

Section 7

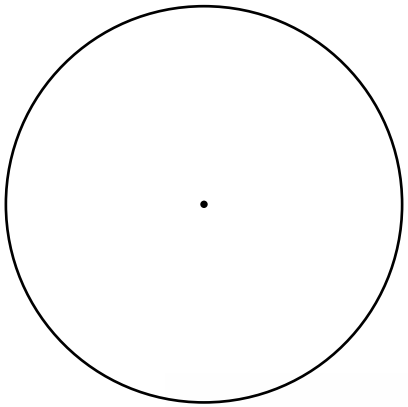

Draw the radius and the diameter of this circle:

Section 8

Find the mean of these numbers:

12 16 17 19 11

Year 6 Maths Activity Mat: 4

Answers

Section 1

At 4am, the temperature is -3°C. By midday the temperature has risen by 11°C. In the following 11 hours, the temperature falls by 14°C. What is the temperature at 11pm?

-6°C

Section 2

Calculate in your head:

254 + 340 = **594**

281 + 412 = **693**

756 – 106 = **650**

501 – 89 = **412**

Section 3

Calculate:

11 × (7 + 2) = **99**

9 + 5 × 5 = **34**

(21 + 9) ÷ 3 = **10**

Section 4

Circle any fraction and decimal equivalent to $\frac{3}{10}$.

0.3 $\frac{9}{30}$ $\frac{10}{40}$ 0.35 $\frac{1}{3}$ $\frac{6}{20}$

Section 5

Angela has $5.25 in her purse, $17.28 in her bank account and $2.70 in her pocket. How much money has she altogether, rounded to the nearest dollar?

$25

Section 6

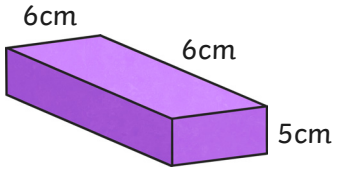

Calculate the volume of this cuboid:

180cm³

Section 7

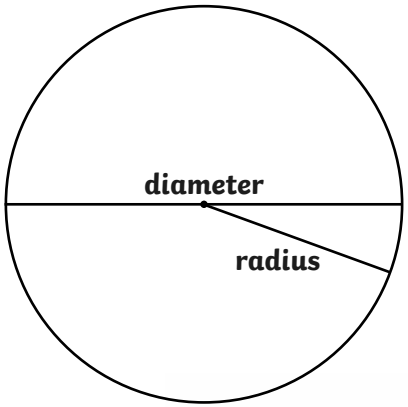

Draw the radius and the diameter of this circle:

Section 8

Find the mean of these numbers:

12 16 17 19 11

15